SNS COLLEGE OF TECHNOLOGY
(An Autonomous Institution)
Coimbatore – 641 035
DEPARTMENT OF MATHEMATICS
23GET276 & VQAR-II

UNIT-IV

Figure series

1.

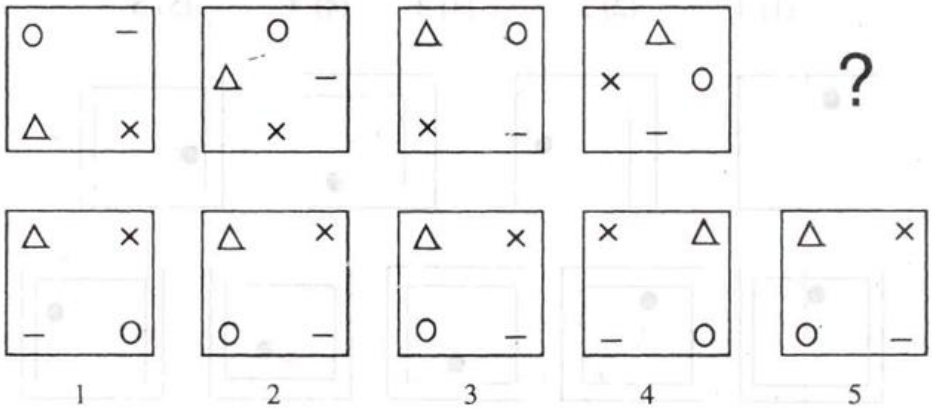

1 2 3 4 5

(1) 1 (2) 2 (3) 3 (4) 4 (5) 5

2

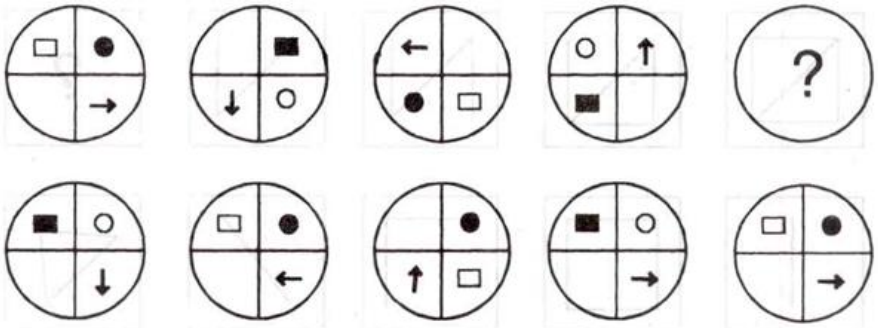

1 2 3 4 5

(1) 1 (2) 2 (3) 3 (4) 4 (5) 5

3.

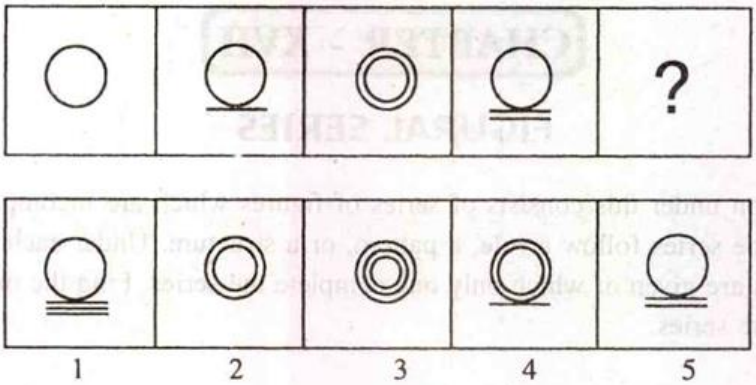

(1) 1 (2) 2 (3) 3 (4) 4 (5) 5

4

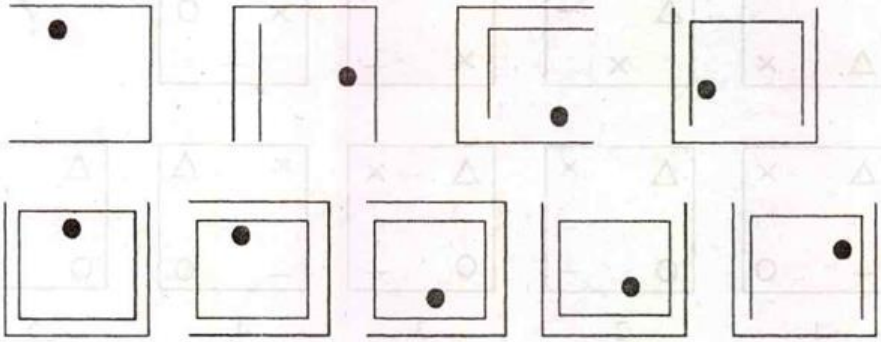

(1) 1 (2) 2 (3) 3 (4) 4 (5) 5

---

(1) 1 (2) 2 (3) 3 (4) 4 (5) 5

5.

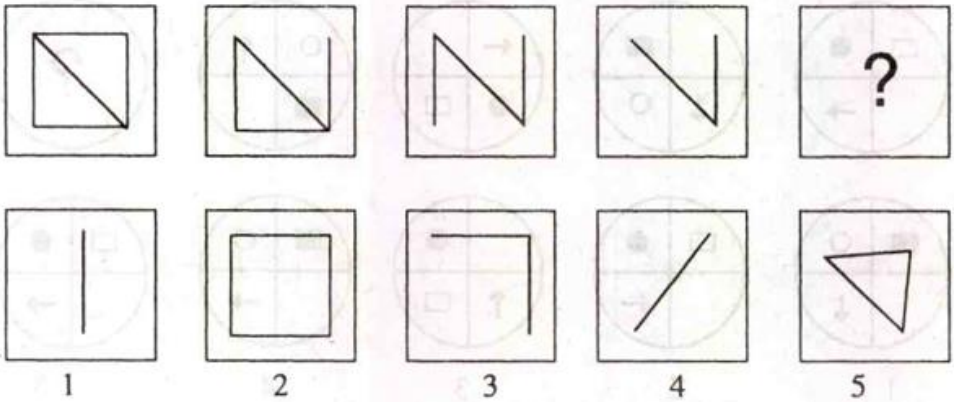

(1) 1 (2) 2 (3) 3 (4) 4 (5) 5

6.

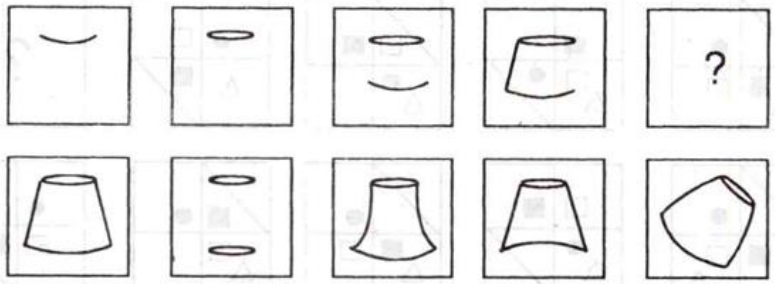

1 2 3 4 5

(1) 1 (2) 2 (3) 3 (4) 4 (5) 5

7

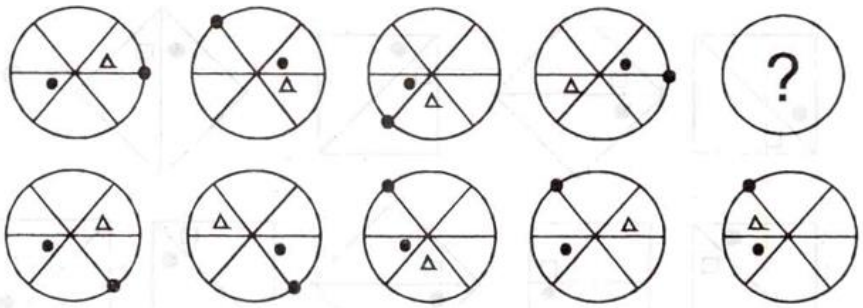

1 2 3 4 5

(1) 1 (2) 2 (3) 3 (4) 4 (5) 5

8

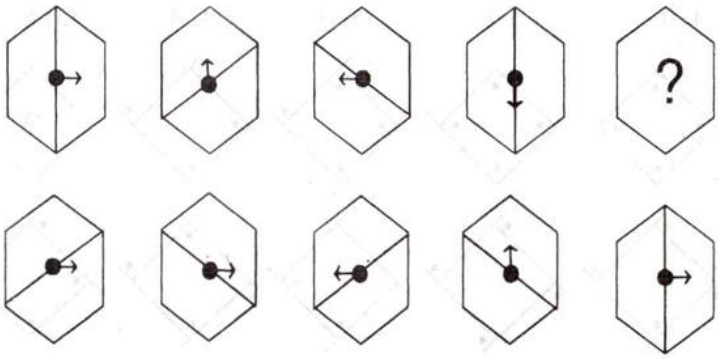

1 2 3 4 5

(1) 1 (2) 2 (3) 3 (4) 4 (5) 5

9.

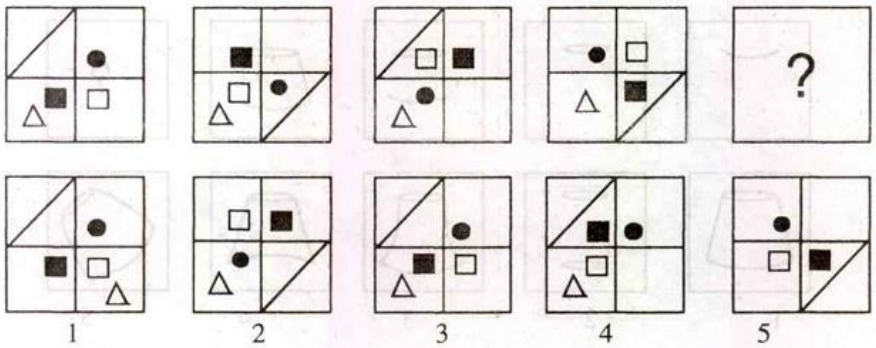

(1) 1 (2) 2 (3) 3 (4) 4 (5) 5

10.

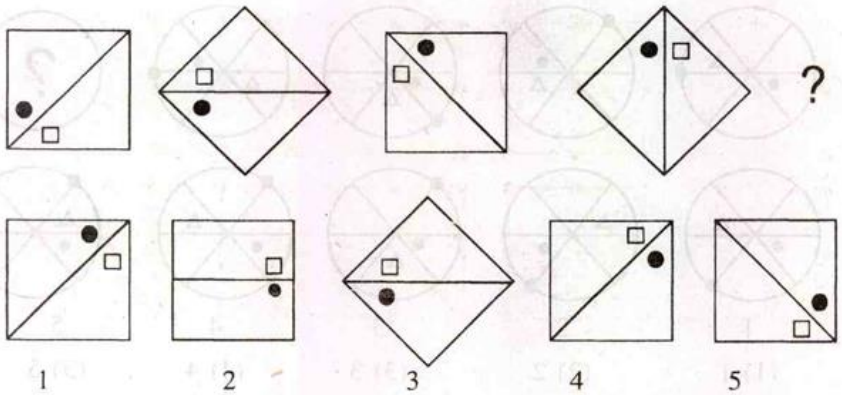

(1) 1 (2) 2 (3) 3 (4) 4 (5) 5

ODD MAN OUT

1. Four of the following five are alike in a certain way and so form a group. Which is the one that does not belong to that group?
   (1) Teacher (2) Engineer
   (3) Architect (4) Doctor
   (5) Scientist
2. Four of the following five are alike in a certain way and so form a group. Which is the one that does not belong to that group?
   (1) Listen (2) Feel
   (3) Think (4) Sing
   (5) Hear
3. Four of the following five are alike in a certain way and so form a group. Which is the one that does not belong to that group?
   (1) Anxiety (2) Anger
   (3) Sorrow (4) Joy
   (5) Feeling
4. Four of the following five words are alike in a certain way and so form a group. Which is the one that does not belong to that group?
   (1) Three (2) Four
   (3) Five (4) Six
   (5) Nine
5. Four of the following five are alike in a certain way and so form a group. Which is the one that does not belong to that group?
   (1) Anxiety (2) Worry
   (3) Inhibition (4) Curiosity
   (5) Weariness
6. Four of the following five are alike in a certain way and hence form a group. Find the one which is different from the other four.
   (1) Rice (2) Wheat
   (3) Barley (4) Mustard
   (5) Bajra

7. Four of the following five are alike in a certain way and hence from a group. Find the one which is different from the other four.
   (1) Arrow (2) Sword
   (3) Knife (4) Axe
   (5) Pistol
8. Four of the following five are alike in a certain way and so form a group. Which is the one that does not belong to that group?
   (1) Pear (2) Jackfruit
   (3) Watermelon (4) Papaya
   (5) Mango
9. Four of the following five are alike in a certain way and so form a group. Which is the one that does not belong to that group?
   (1) Pencil (2) Sharpener
   (3) Blackboard (4) Chalk
   (5) Pen
10. Four of the following five are alike in a certain way and so form a group. Which is one that does not belong to that group?
   (1) Tortoise (2) Frog
   (3) Rat (4) Mongoose
   (5) Snake

MIRROR IMAGE, WATER IMAGE & EMBEDDED IMAGE

I. Mirror Images of Capital Letters

A	A
B	B
C	C
D	D
E	E
F	F
G	G
H	H
I	I
J	J
K	K
L	L
M	M

N	N
O	O
P	P
Q	Q
R	R
S	S
T	T
U	U
V	V
W	W
X	X
Y	Y
Z	Z

II Mirror Images of Small Letters

a	a
b	b
c	c
d	d
e	e
f	f
g	g
h	h
i	i
j	j
k	k
l	l
m	m

n	n
o	o
p	p
q	q
r	r
s	s
t	t
u	u
v	v
w	w
x	x
y	y
z	z

III. Mirror Images of Numbers

0	0
1	1
2	2
3	3
4	4
5	5

6	6
7	7
8	8
9	9
10	10

DIRECTIONS (Q.1 to Q.15) : Find the correct option for the mirror images for the following questions.

1. DREAM | ?

(1) MAERD (2) DREAM
(3) MAERD (4) MAERD

2. NEWS | ?

(1) SWEN (2) NEWS
(3) NEWS (4) SWEN

3. jealous | ?

(1) jealous (2) jealous
(3) soulaej (4) jealous

4. 312568 | ?

(1) 312568 (2) 312568
(3) 312568 (4) 312568

5. Rotate the mirror image 90° clockwise.

B | B

(1) B (2) B
(3) B (4) B

DIRECTIONS (Qs. 33-40) : In each of the following questions, choose the correct mirror-image of the Fig. (X) from amongst the four alternatives (1), (2), (3) and (4) given along with it.

33.

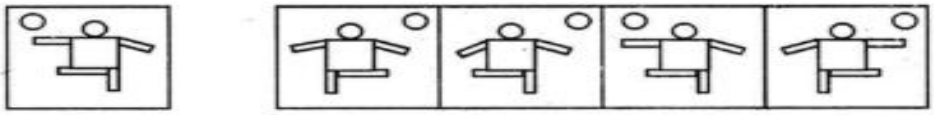

(X) (1) (2) (3) (4)

34.

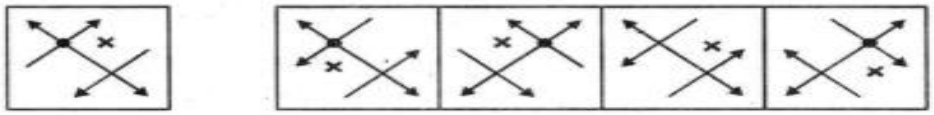

(X) (1) (2) (3) (4)

35.

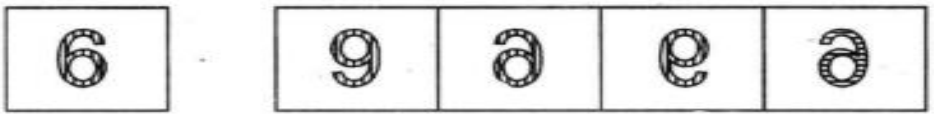

(X) (1) (2) (3) (4)

Water Image

The reflection of an object as seen in water is called its water image. It is the inverted image obtained by turning the object upside down.

Water-images of capital letters

Letters	A	B	C	D	E	F	G	H	I	J	K	L	M
Water-image	A	B	C	D	E	F	G	H	I	J	K	L	M
Letters	N	O	P	Q	R	S	T	U	V	W	X	Y	Z
Water-image	N	O	P	Q	R	S	T	U	V	W	X	Y	Z

Water-images of small letters

Letters	a	b	c	d	e	f	g	h	i	j	k	l	m
Water-image	a	b	c	d	e	f	g	h	i	j	k	l	m
Letters	n	o	p	q	r	s	t	u	v	w	x	y	z
Water-image	n	o	p	q	r	s	t	u	v	w	x	y	z

Water-images of numbers

Letters	0	1	2	3	4	5	6	7	8	9
Water-image	0	1	2	3	4	5	6	7	8	9

Exercise 2 Water Images

DIRECTIONS (for Q.1 to Q.15)

Find the correct option for the water images for the following questions.

1. PLEDGE
   ?
   (1) PLEDGE (2) PLEDGE
   (3) PLEDGE (4) PLEDGE

2. heLP
   ?
   (1) (2)
   (3) (4)

3. DOLLAR
   ?
   (1) DOLLAR (2) DOLLAR
   (3) DOLLAR (4) DOLLAR

4. absence
   ?
   (1) (2)
   (3) (4)

5. 918423
   ?
   (1) (2)
   (3) (4)

6. What will be the water image of given diagram?
   ?
   (1) (2)
   (3) (4)

7. gLad
   ?
   (1) (2)
   (3) (4)

DIRECTIONS (Qs. 21-24) : In each of the following questions, you are given a combination of alphabets and/or numbers followed by four alternatives (1), (2), (3) and (4). Choose the alternative which most closely resembles the water image of the given combination.

21. FROG

(1)
(2) GORF
(3)
(4)

22. U4P15B7

(1)
(2)
(3)
(4)

23. GR98AP76ES

(1)
(2)
(3)
(4)

24. A1M3b

(1)
(2)
(3)
(4)