SNS COLLEGE OF TECHNOLOGY

(An Autonomous Institution)
Approved by AICTE, New Delhi, Affiliated to Anna University, Chennai
Accredited by NAAC-UGC with 'A++' Grade (Cycle III) &
Accredited by NBA (B.E - CSE, EEE, ECE, Mech & B.Tech.IT)
COIMBATORE-641 035, TAMIL NADU

DEPARTMENT OF EEE

Course Code & Name : **23EET101- Basic Electrical and Electronics Engineering**

Course Faculty : Ms.R.Revathi

Puzzles / In Class Activities

Find / Write the Answers:

Action	Electrical Circuits
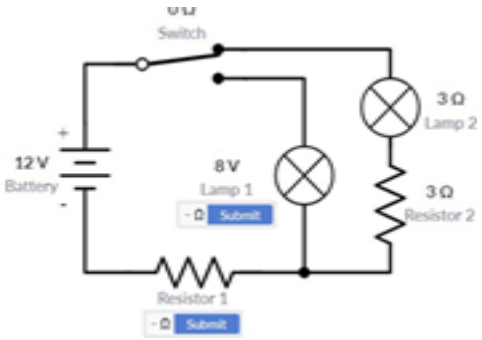 The current is 1500ma ,If the switch is operated on opposite direction what will be the current.	---------- (mA)
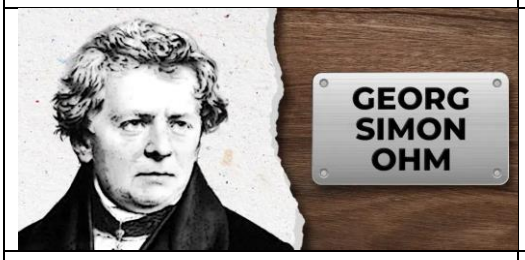	
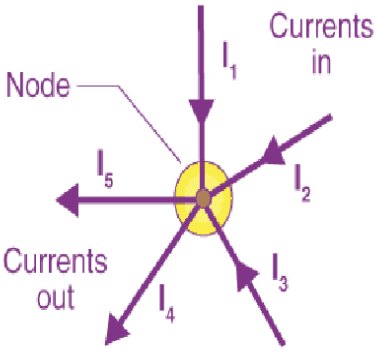 Observe the given circuit picture and find the equation.	

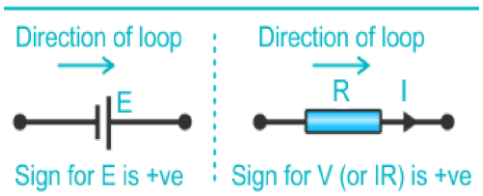 Direction of loop E Sign for E is +ve Direction of loop R I Sign for V (or IR) is +ve	
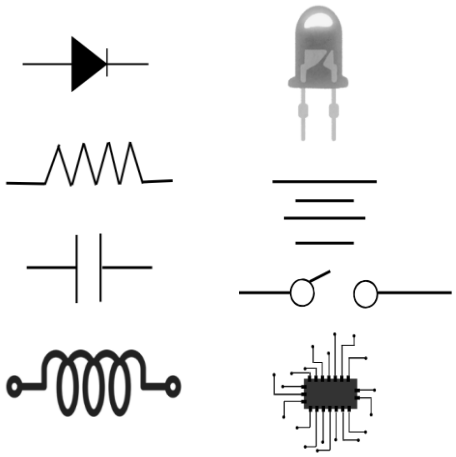	